how many hearts?

www.supersimplelearning.com

Count. Circle.

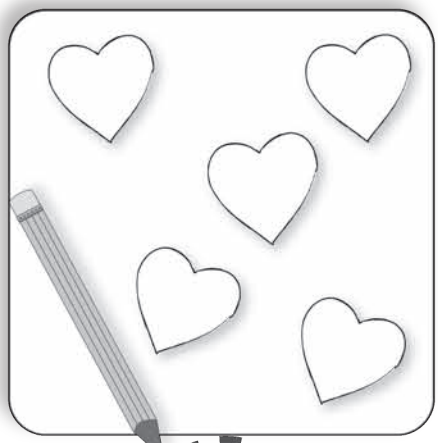

3 5 2

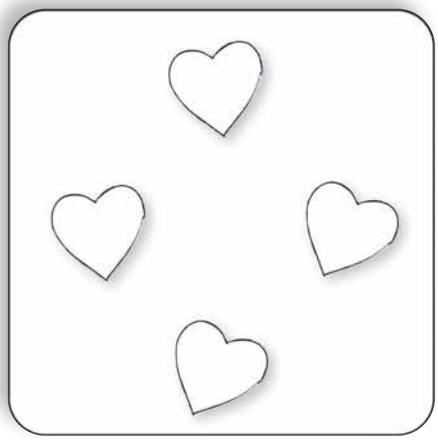

7 4 5

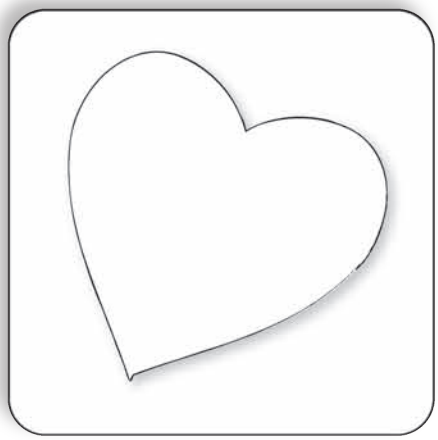

9 1 3

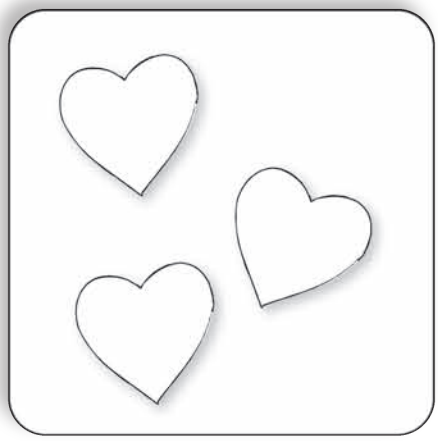

3 9 1

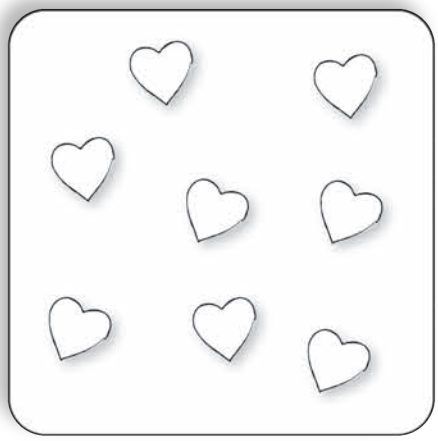

1 8 7

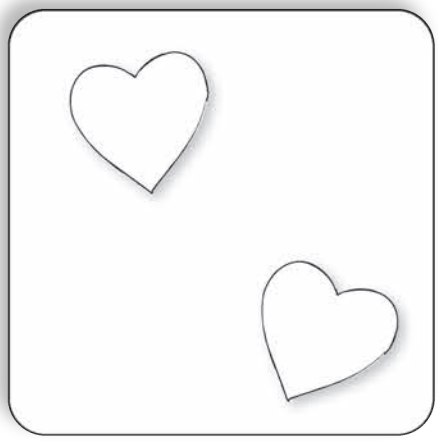

2 7 8

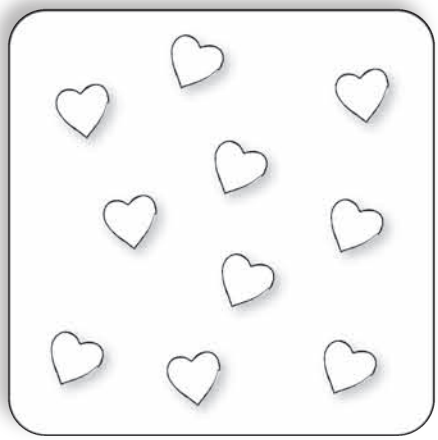

3 7 10

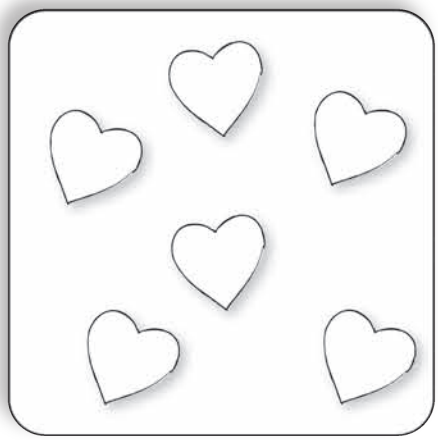

4 5 6

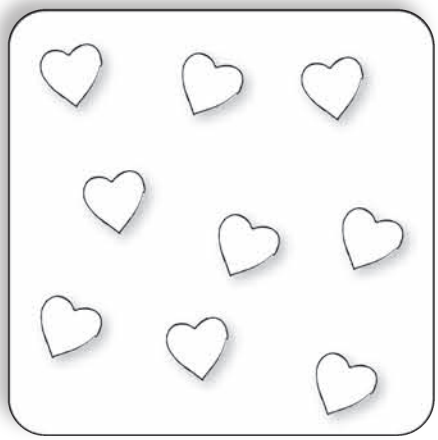

6 10 9

© 2009. Super Simple Learning.